Electric Circuit symbols

Q1. Write the name for each of the circuit symbols in the box on the right

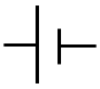	Cell
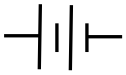	Battery
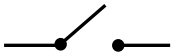	Open Switch
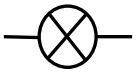	Bulb/Lamp
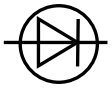	Diode
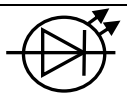	Light emitting diode (LED)
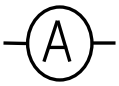	Ammeter
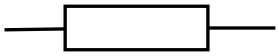	Fixed value resistor
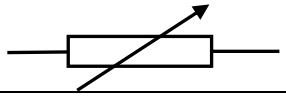	Variable resistor
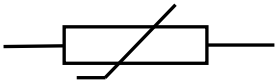	Thermistor
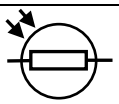	Light dependent resistor
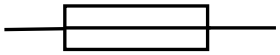	Fuse
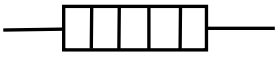	Heater
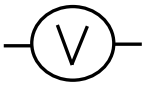	Voltmeter

Copyright © Scienceworksheets.co.uk 2023